## Kiwi Kai Really Tricky Problem 1

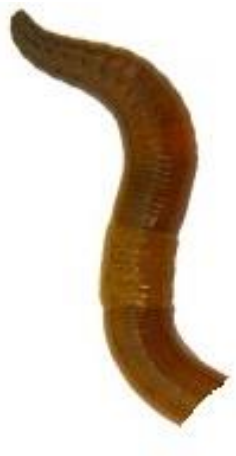

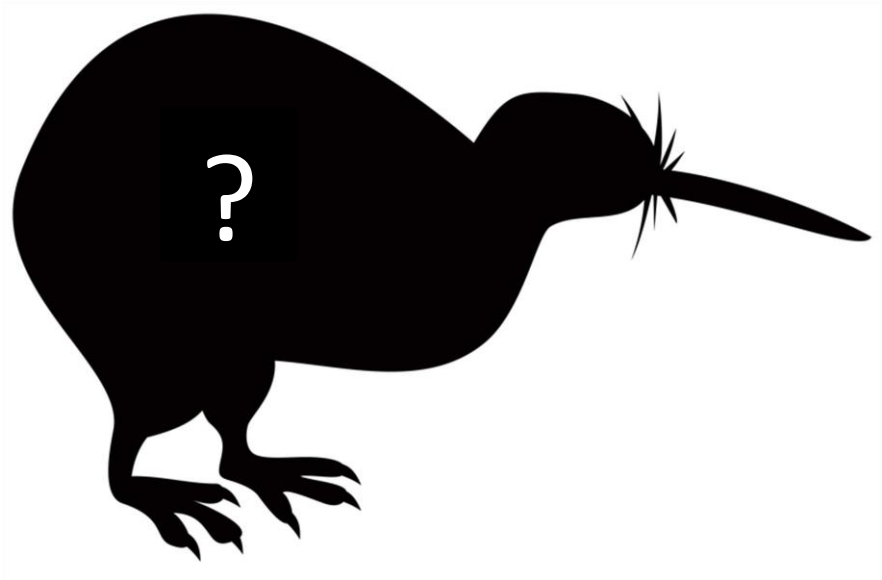

Some hungry kiwi went hunting for worms together.

Their share was only one half of a worm each!

How many kiwi went hunting and how many worms did they find?

## Kiwi Kai Really Tricky Problem 2

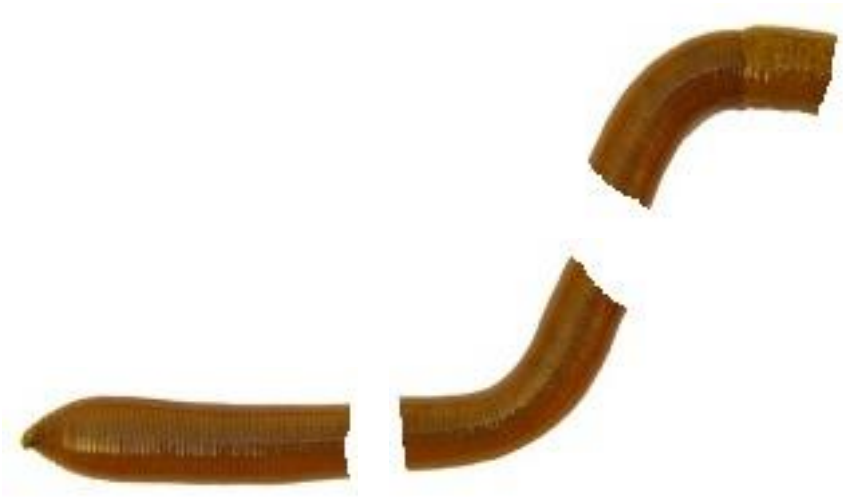

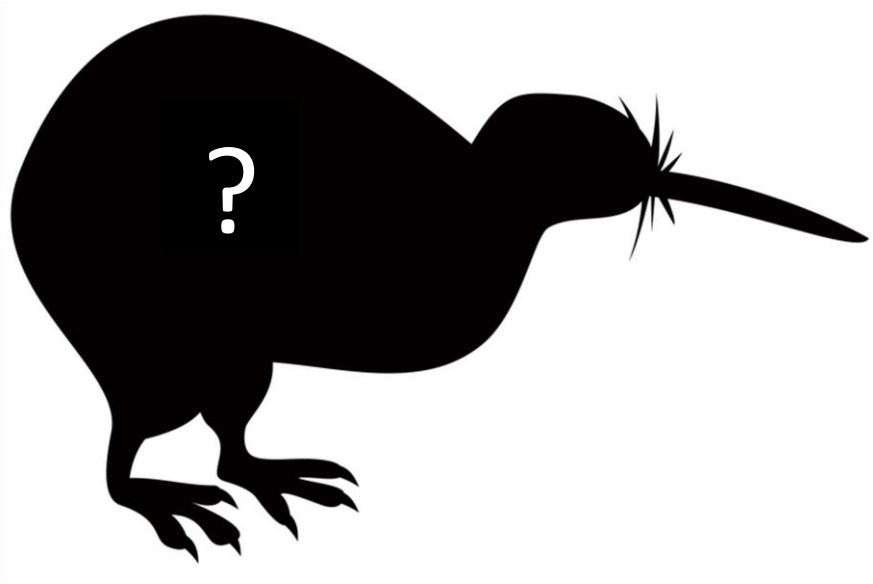

Some hungry kiwi went hunting for worms together.

Their share was only three quarters of a worm each!

How many kiwi went hunting and how many worms did they find?

## Kiwi Kai Really Tricky Problem 3

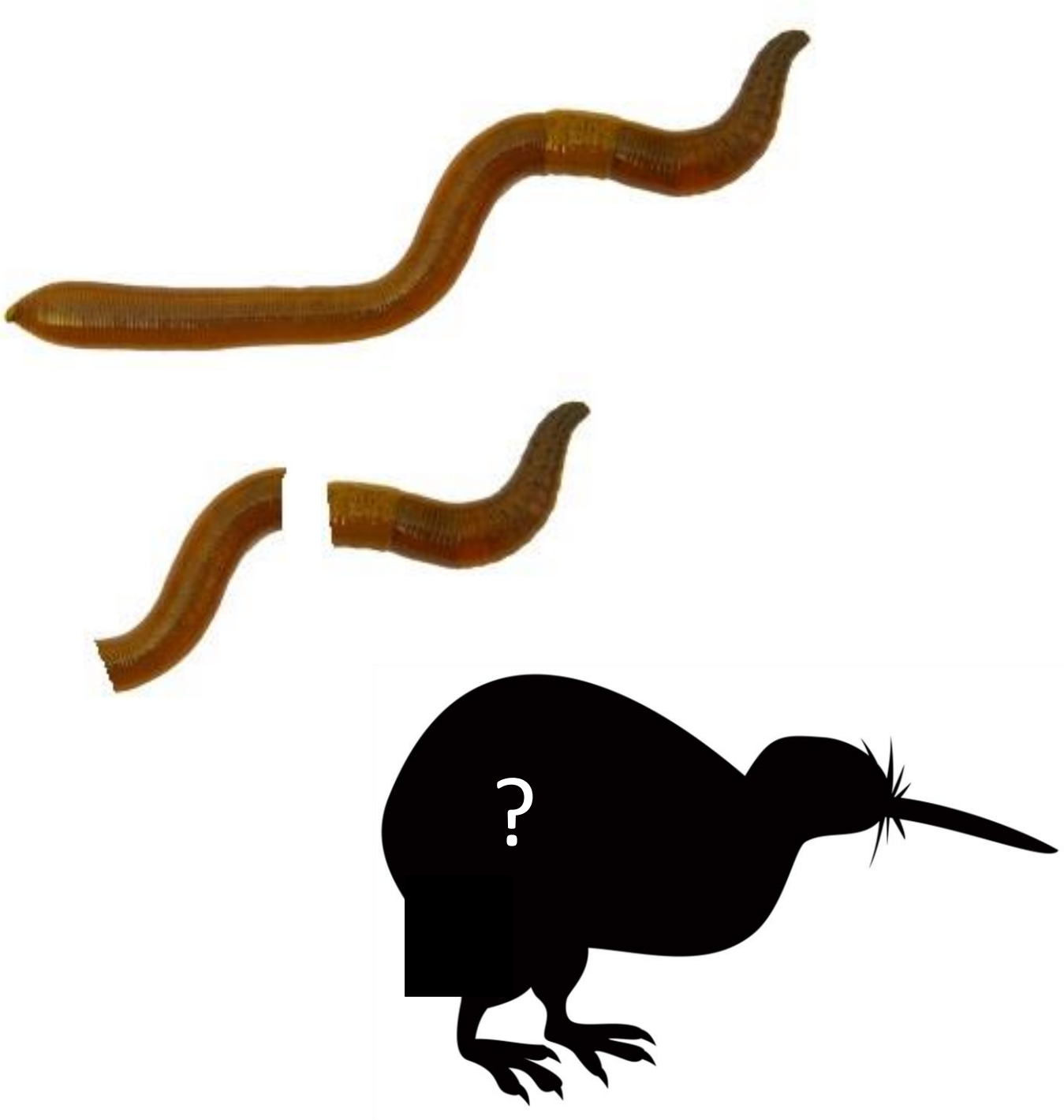

Some hungry kiwi went hunting for worms together.

Their share was one and two thirds of a worm each!

How many kiwi went hunting and how many worms did they find?