That Old?

Activity

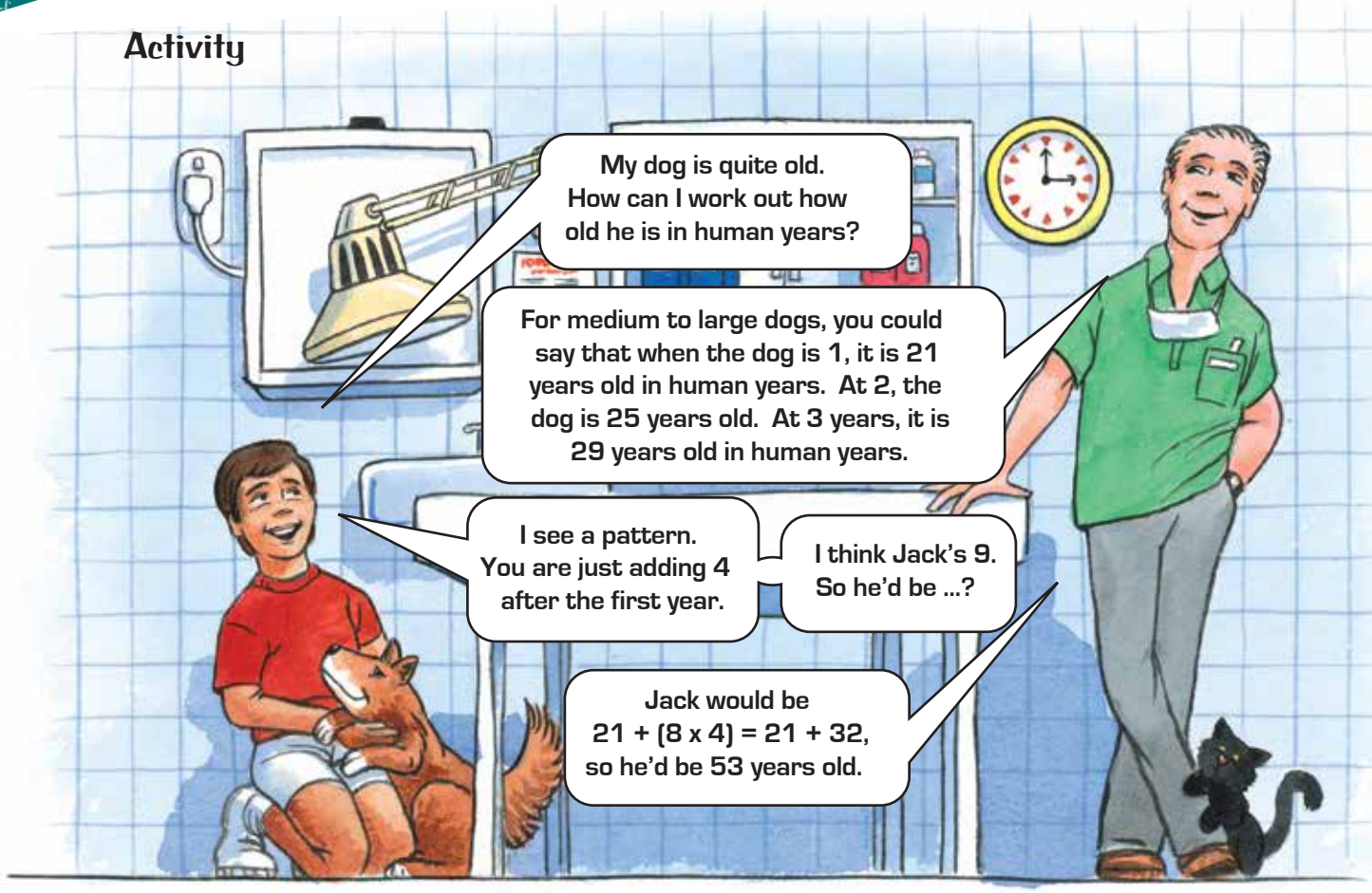

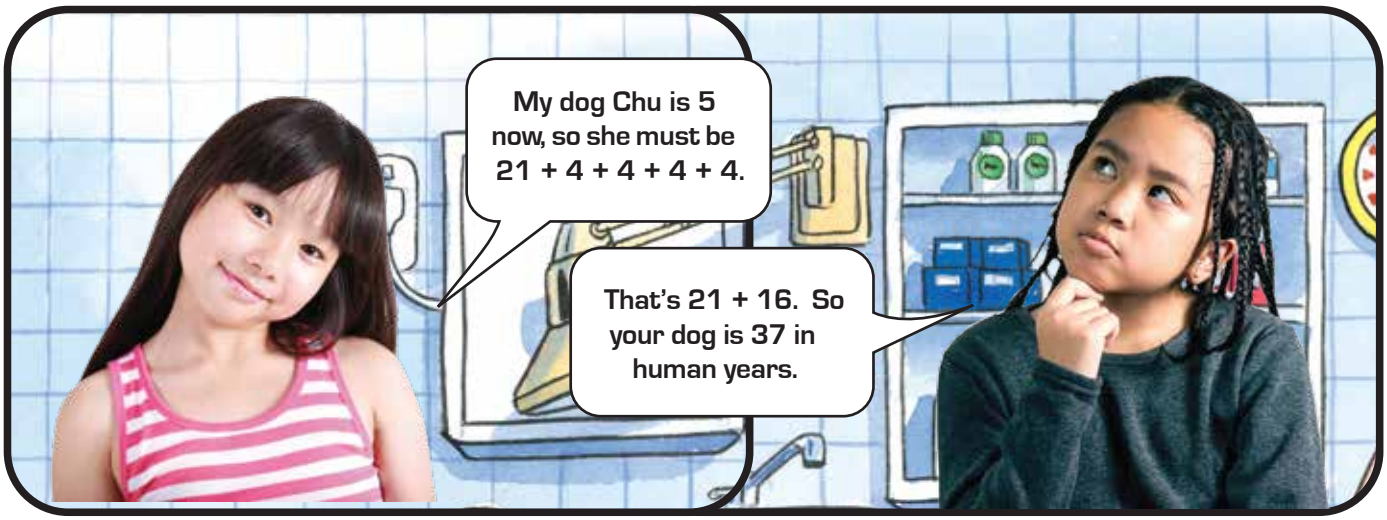

1. a. How old would Chu be in human years when she is:

   i. 11 years old? ii. 14 years old?

   b. How old was Jack in human years when he was:

   i. 7 years old? ii. 8 years old?

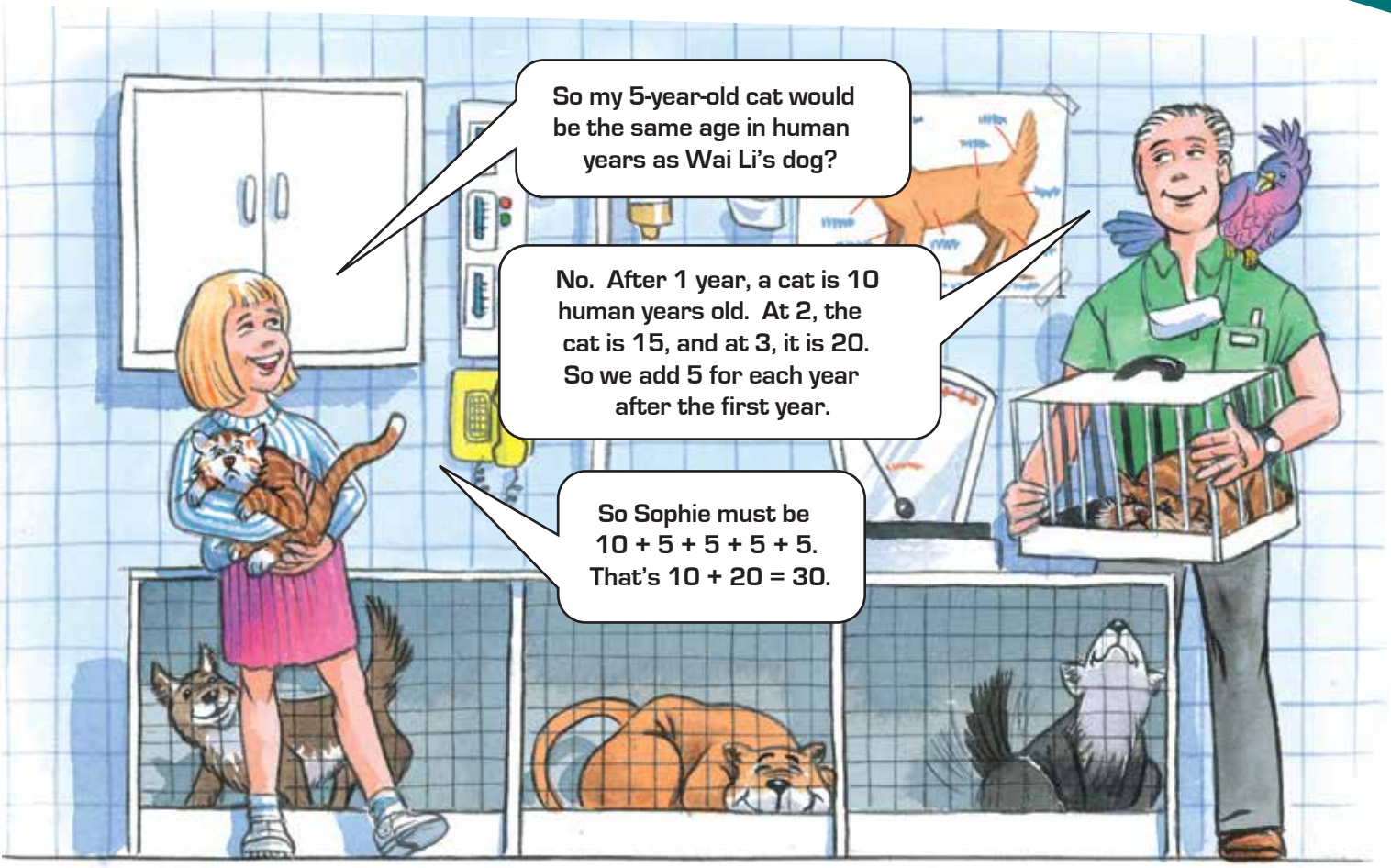

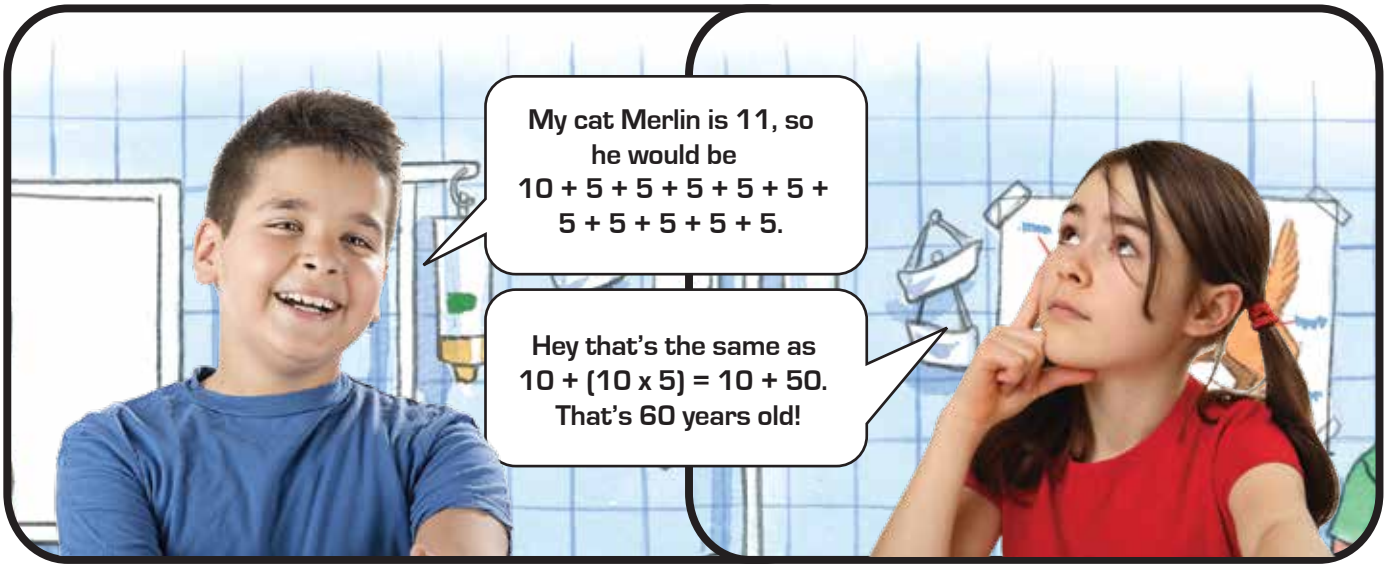

2. How old would a cat be in human years if it were:

a. 9 years old? b. 12 years old? c. 14 years old?

Investigation

Make a table to show the ages of a cat and a dog in human years from 1 to 20 years of life. What do you notice from this table? Can cats and dogs ever be the same age in human years?