One Good Turn

You need ✓ a set of pattern blocks ✓ a classmate

Activity

1. a. Make each figure below using pattern blocks.

   b. With each figure, find its centre and describe its rotational symmetry.

i.

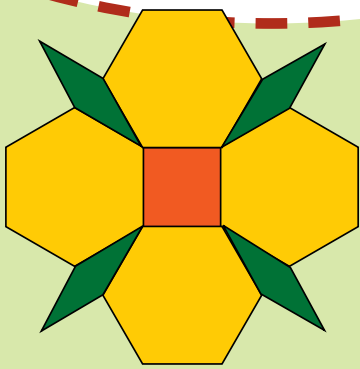

ii.

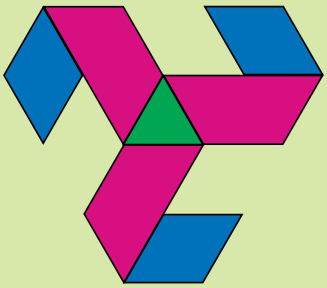

iii.

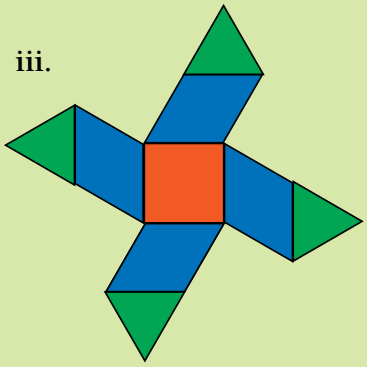

iv.

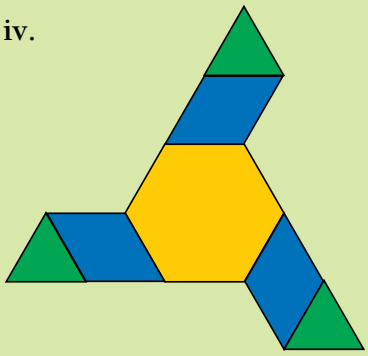

v.

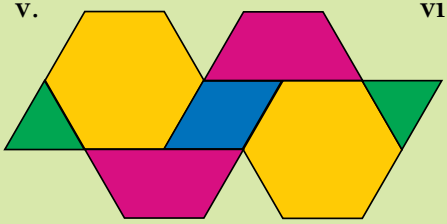

vi.

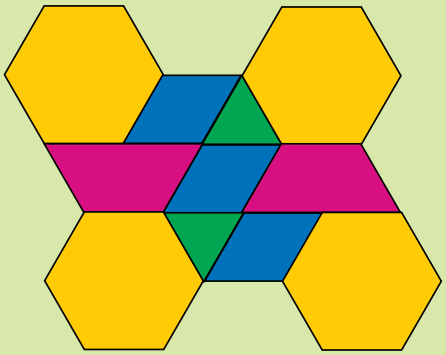

vii.

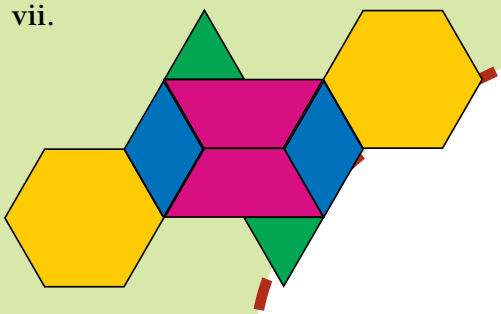

2. a. Using pattern blocks, make up your own figure with rotational symmetry.

   b. Ask a classmate to find its centre and describe its symmetry.